1

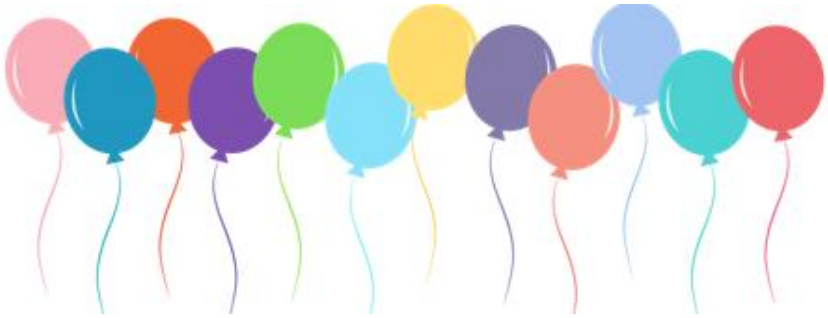

How many balloons are there?

A. 8 C. 12

B. 14 D. 10

Count to 120

2

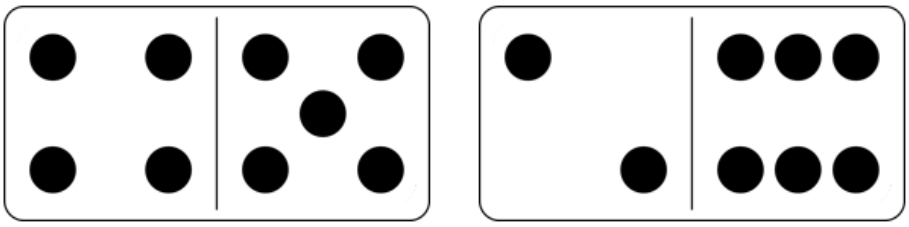

How many total dots are there on the dominos?

A. 20 C. 16

B. 15 D. 17

Count to 120

3

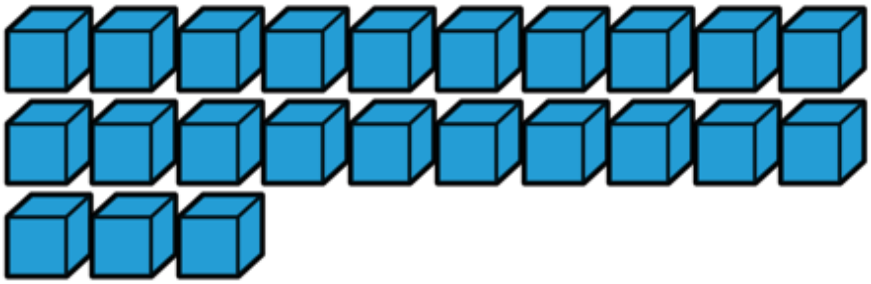

Count the blocks.
How many are there?

A. 13 C. 23

B. 30 D. 27

Count to 120

4

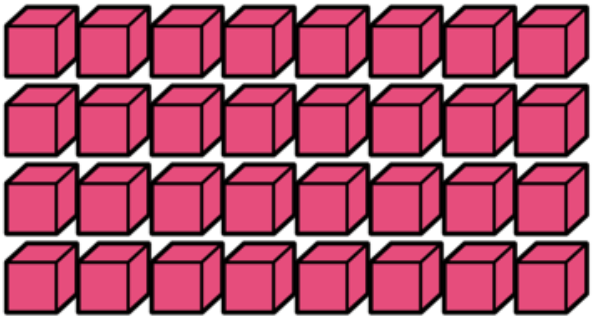

Count the blocks.
How many are there?

A. 22 C. 36

B. 40 D. 32

Count to 120

5

1	2	3	4	5	6	7	8	9	10
11	12	13	14	15	16	17	18	19	20
21	22	23	24	25	26	27	28	29	30
31	32	33	34	35	36	37	38	39	40
41	42	43	44	45	46	47	48	49	50
51	52	53	54	55	56	57	58	59	60
61	62	63	64	65	66	67	68	69	70
71		73	74	75	76	77	78	79	80
81	82	83	84	85	86	87	88	89	90
91	92	93	94	95	96	97	98	99	100

Which number is missing on the hundreds chart?

A. 70 C. 71

B. 72 D. 62

Count to 120

© One Stop Teacher Shop